Creazione di orologi Nome:

Disegna la lancetta delle ore e dei minuti sull'orologio in modo che rappresenti l'ora indicata.

1) 4:30

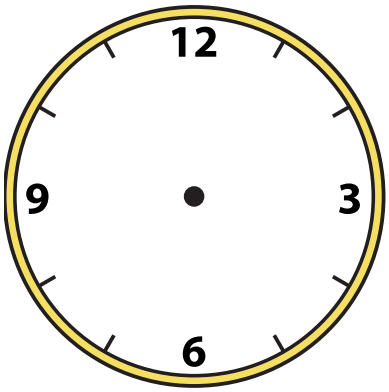

2) 9:30

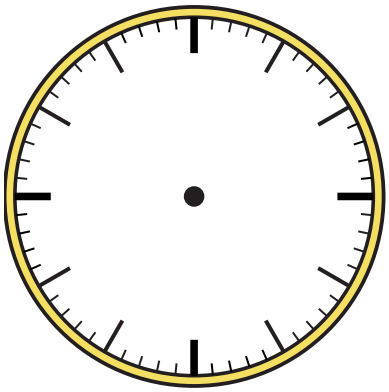

3)

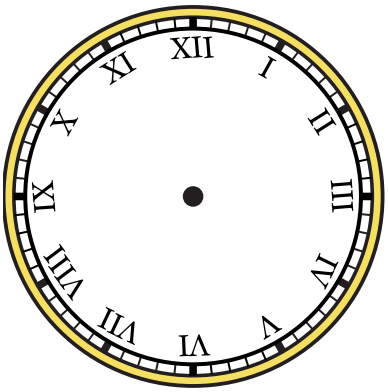

12:45

4)

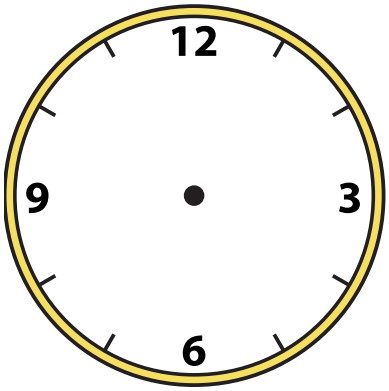

12:00

5)

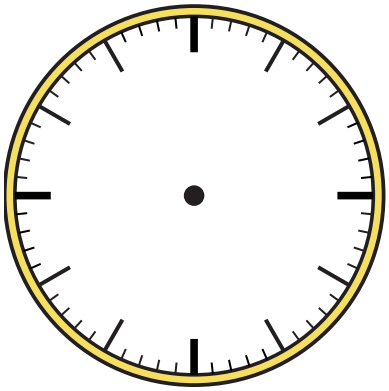

11:00

6) 8:15

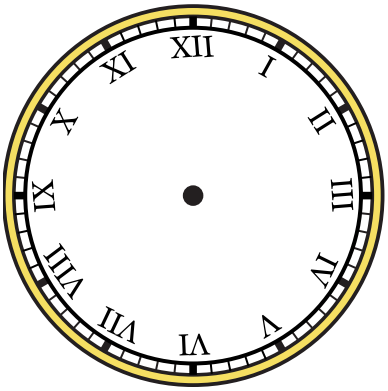

7) 3:00

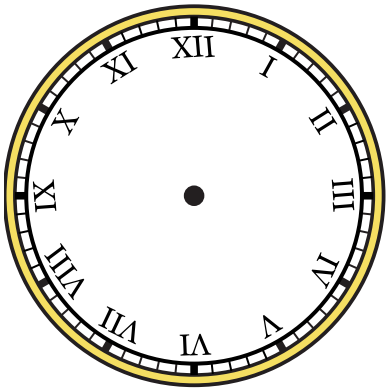

8) 5:30

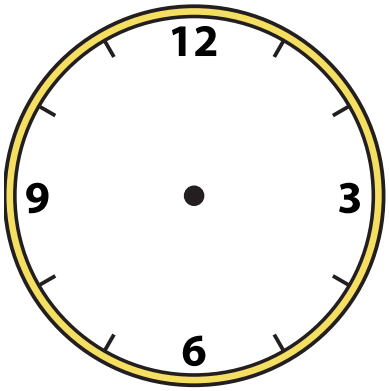

9)

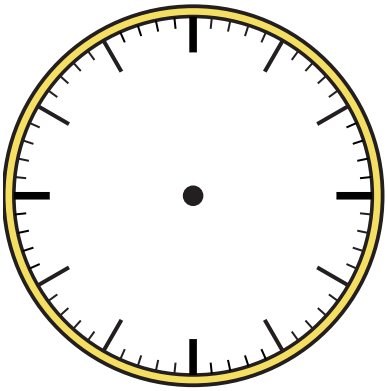

10:15

Creazione di orologi

Nome: **Soluzioni**

Disegna la lancetta delle ore e dei minuti sull'orologio in modo che rappresenti l'ora indicata.

1) 4:30

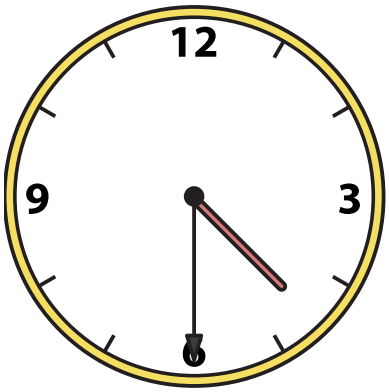

2) 9:30

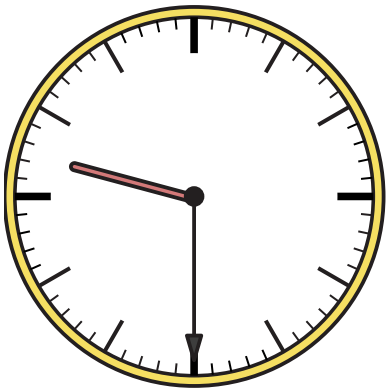

3)

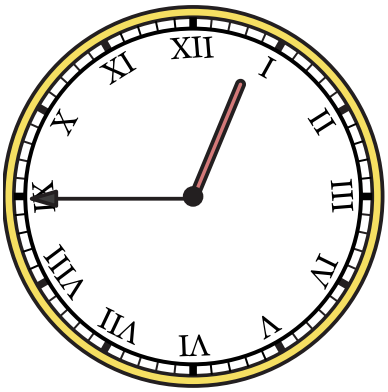

12:45

4)

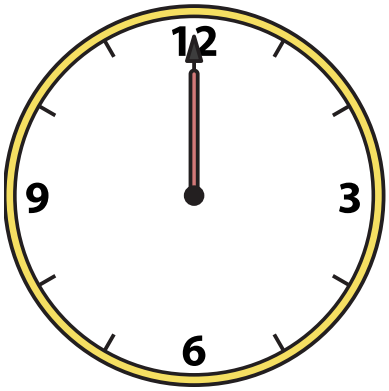

12:00

5)

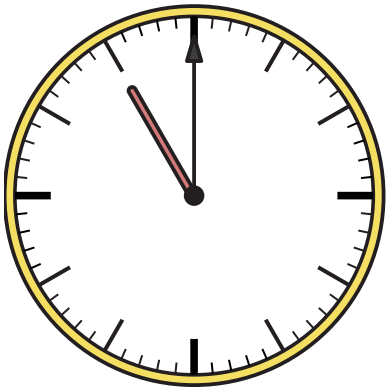

11:00

6) 8:15

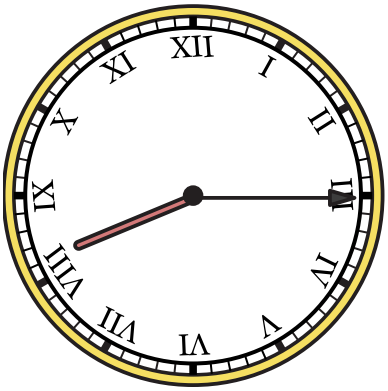

7) 3:00

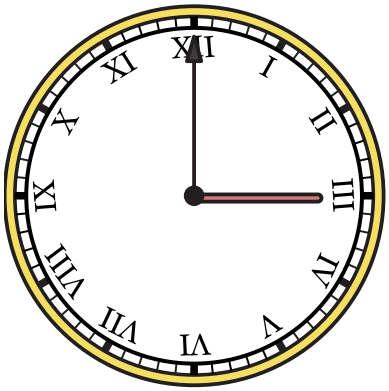

8) 5:30

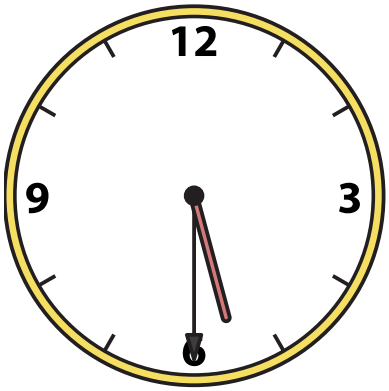

9)

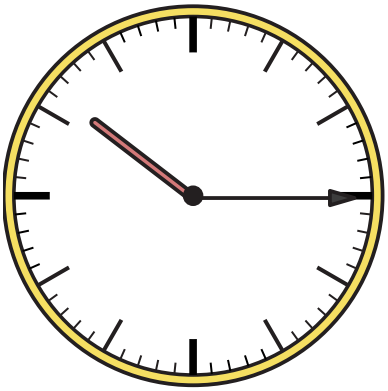

10:15