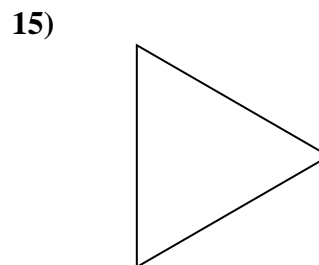
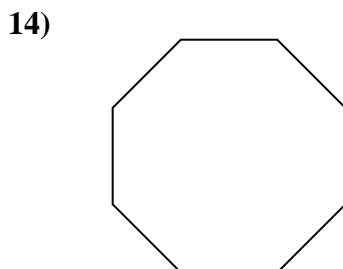
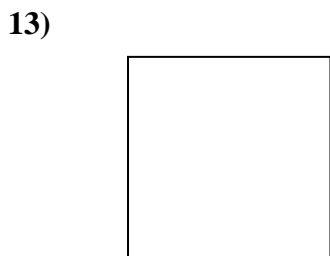
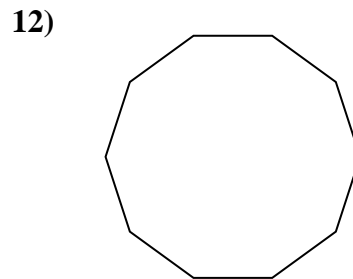
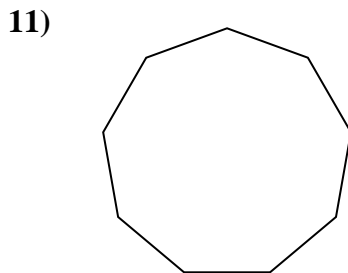
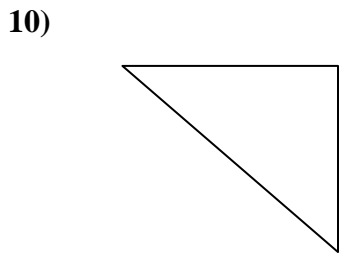
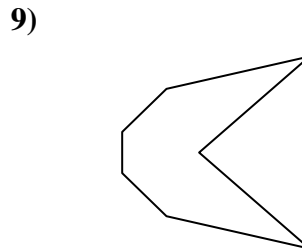
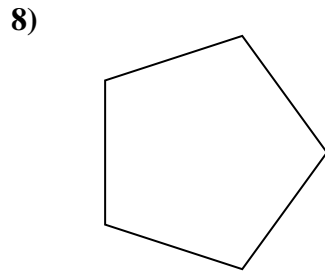
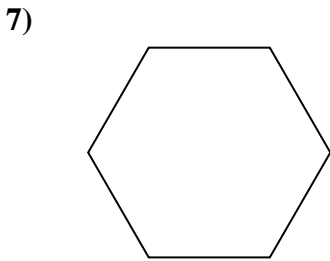
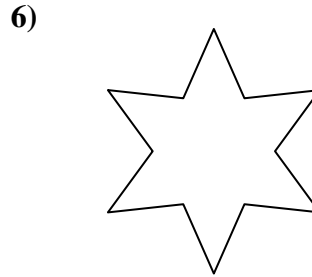
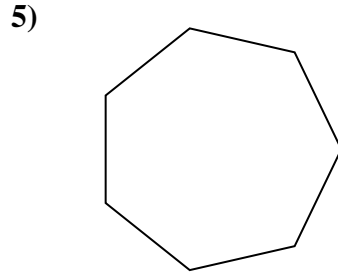
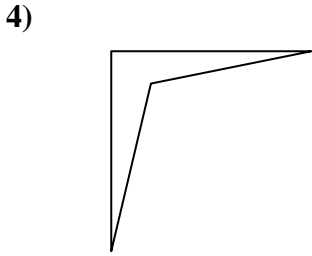
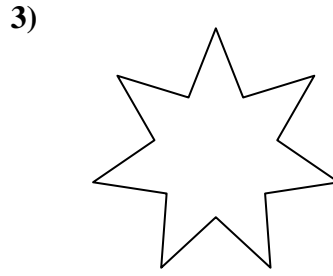

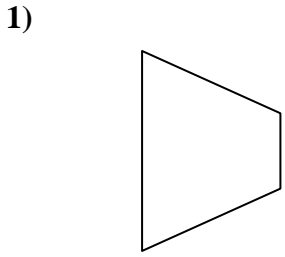




Determina se le forme rappresentate sono regolari o irregolari.

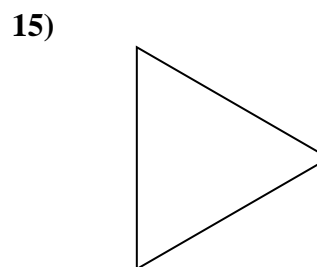
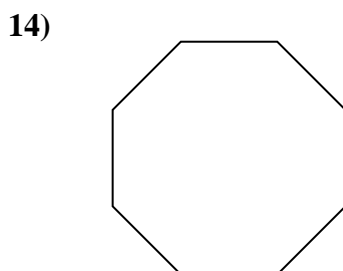
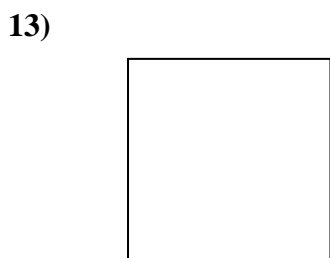
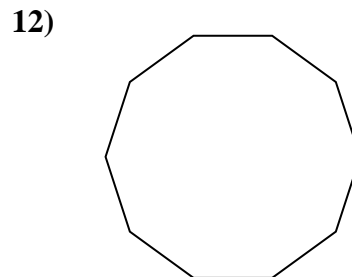
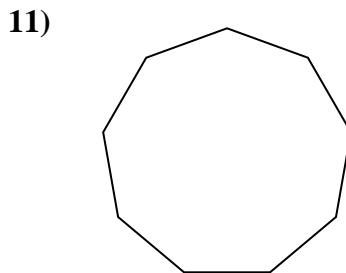
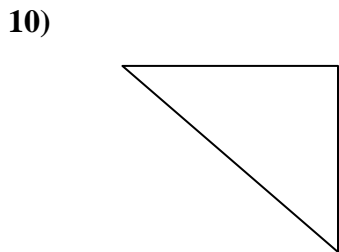
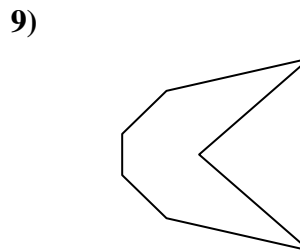
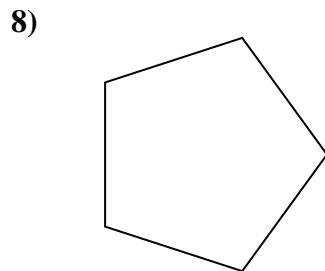
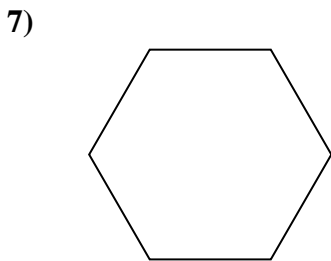

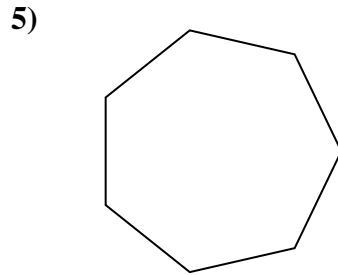
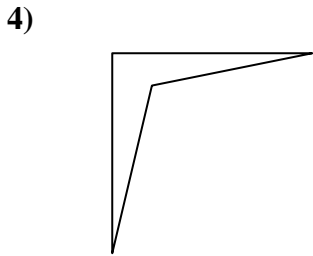

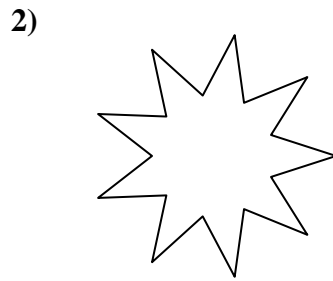
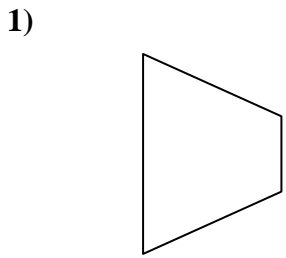
**Risposte**



- 1. \_\_\_\_\_
- 2. \_\_\_\_\_
- 3. \_\_\_\_\_
- 4. \_\_\_\_\_
- 5. \_\_\_\_\_
- 6. \_\_\_\_\_
- 7. \_\_\_\_\_
- 8. \_\_\_\_\_
- 9. \_\_\_\_\_
- 10. \_\_\_\_\_
- 11. \_\_\_\_\_
- 12. \_\_\_\_\_
- 13. \_\_\_\_\_
- 14. \_\_\_\_\_
- 15. \_\_\_\_\_



Determina se le forme rappresentate sono regolari o irregolari.



**Risposte**

1. **Irregolare**

2. **Irregolare**

3. **Irregolare**

4. **Irregolare**

5. **Regolare**

6. **Irregolare**

7. **Regolare**

8. **Regolare**

9. **Irregolare**

10. **Irregolare**

11. **Regolare**

12. **Regolare**

13. **Regolare**

14. **Regolare**

15. **Regolare**