Identifica le forme

Nome:

**Determina se le figure rappresentate sono 'Triangolo', 'Quadrato','Rettangolo', 'Esagono' o 'Altro'.**

**1)**

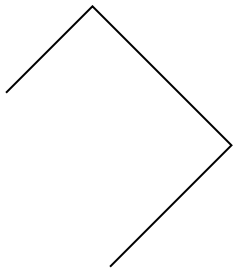

**2)**

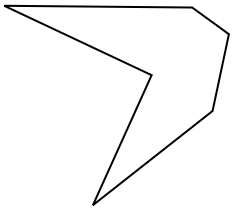

**3)**

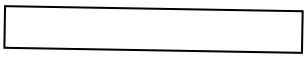

**4)**

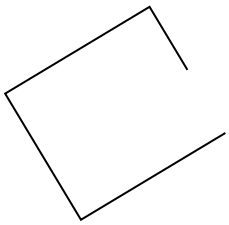

**5)**

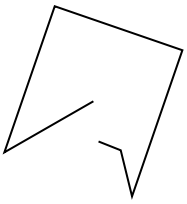

**6)**

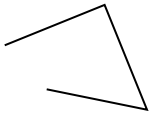

**7)**

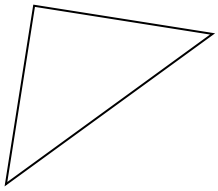

**8)**

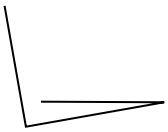

**9)**

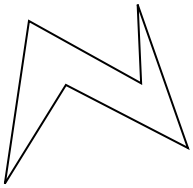

**10)**

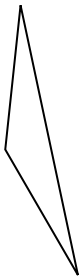

**11)**

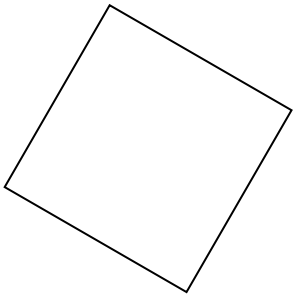

**12)**

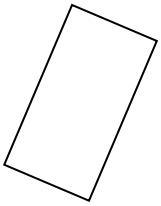

**13)**

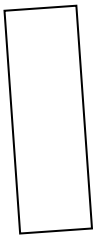

**14)**

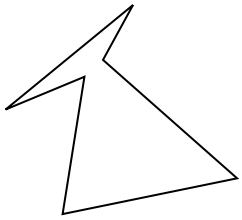

**15)**

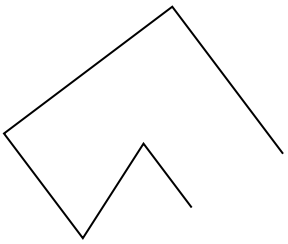

## Risposte

1. _____
2. _____
3. _____
4. _____
5. _____
6. _____
7. _____
8. _____
9. _____
10. _____
11. _____
12. _____
13. _____
14. _____
15. _____



| | | | | | | | | | | |
|---|---|---|---|---|---|---|---|---|---|---|
| 1-10 | 93 | 87 | 80 | 73 | 67 | 60 | 53 | 47 | 40 | 33 |
| 11-15 | 27 | 20 | 13 | 7 | 0 | | | | | |

Identifica le forme

Nome: **Soluzioni**

**Determina se le figure rappresentate sono 'Triangolo', 'Quadrato','Rettangolo', 'Esagono' o 'Altro'.**

**1)**

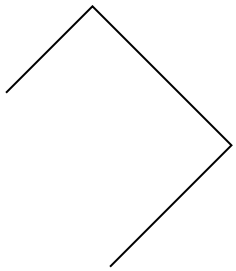

**2)**

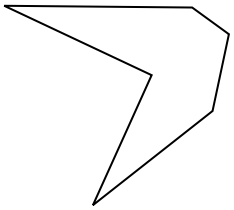

**3)**

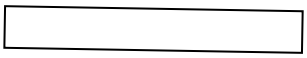

**4)**

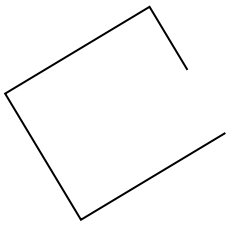

**5)**

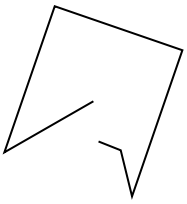

**6)**

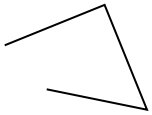

**7)**

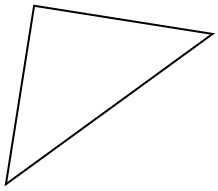

**8)**

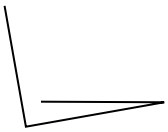

**9)**

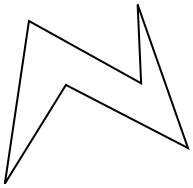

**10)**

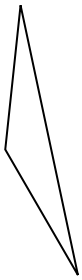

**11)**

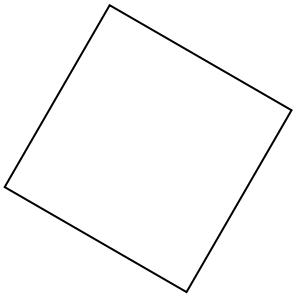

**12)**

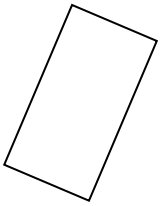

**13)**

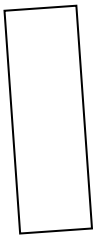

**14)**

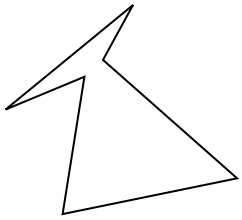

**15)**

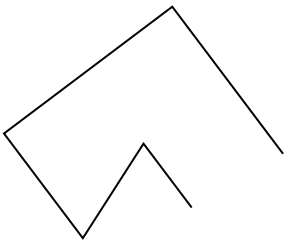

**Risposte**

1. Altro
2. Esagono
3. rectangle
4. Altro
5. Altro
6. Altro
7. triangle
8. Altro
9. Esagono
10. triangle
11. square
12. rectangle
13. rectangle
14. Esagono
15. Altro



| | | | | | | | | | | |
|---|---|---|---|---|---|---|---|---|---|---|
| 1-10 | 93 | 87 | 80 | 73 | 67 | 60 | 53 | 47 | 40 | 33 |
| 11-15 | 27 | 20 | 13 | 7 | 0 | | | | | |