Abbina le addizioni

Nome:

Esprimi il problema visivo come un'equazione con risposta.

1)

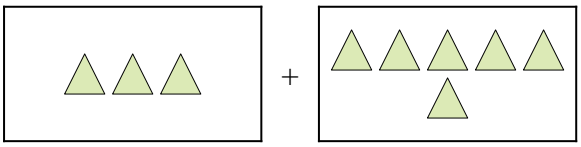

2)

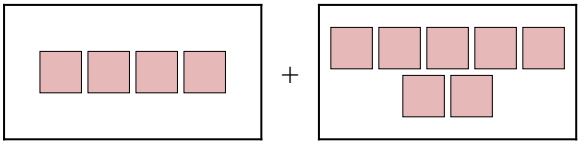

3)

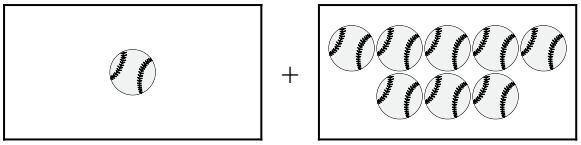

4)

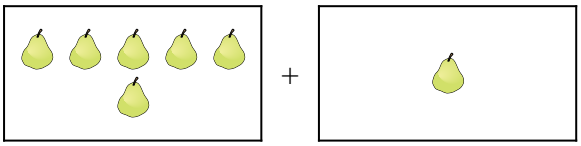

5)

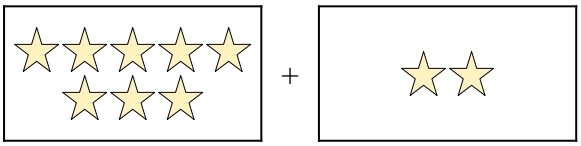

6)

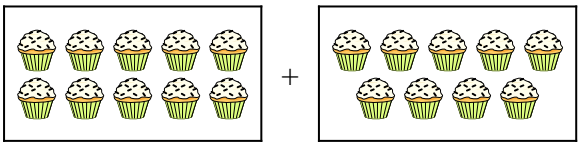

7)

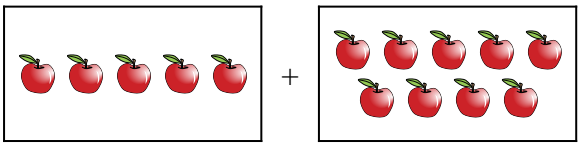

8)

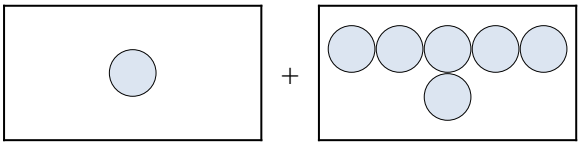

9)

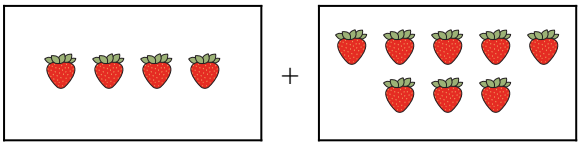

10)

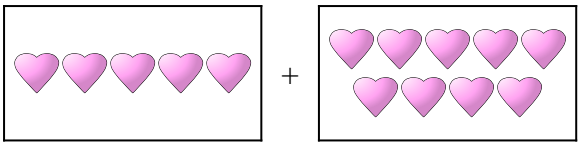

Risposte

1. _____
2. _____
3. _____
4. _____
5. _____
6. _____
7. _____
8. _____
9. _____
10. _____

1-10	90	80	70	60	50	40	30	20	10	0

Abbina le addizioni

Nome: **Soluzioni**

Esprimi il problema visivo come un'equazione con risposta.

1)

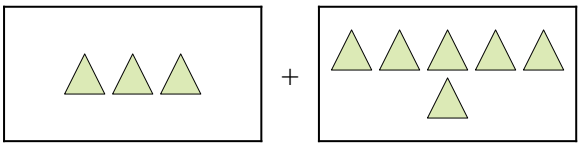

2)

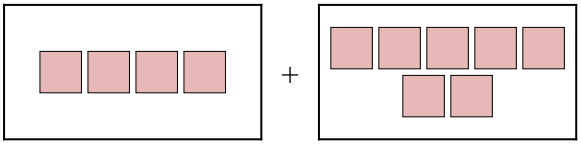

3)

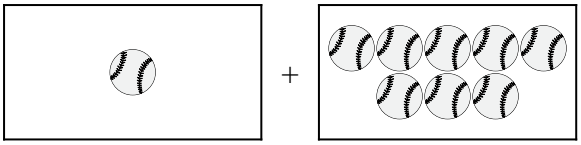

4)

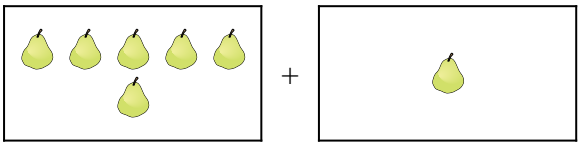

5)

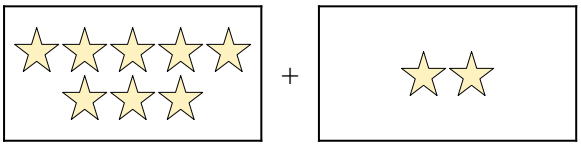

6)

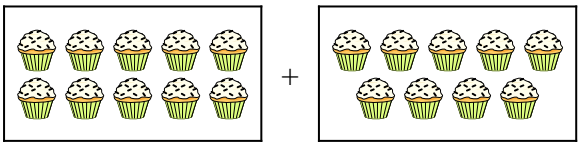

7)

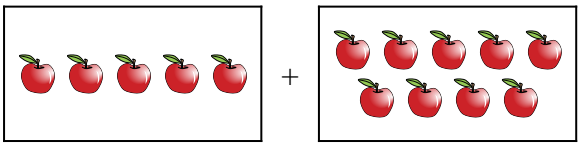

8)

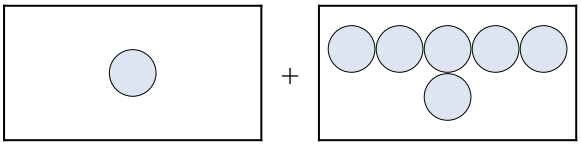

9)

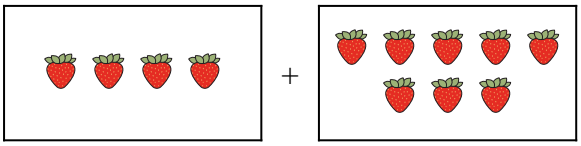

10)

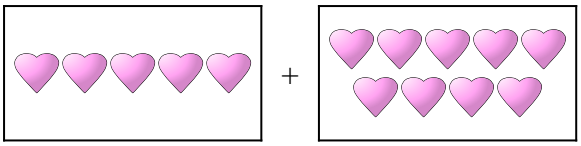

Risposte

1. **3 + 6 = 9**
2. **4 + 7 = 11**
3. **1 + 8 = 9**
4. **6 + 1 = 7**
5. **8 + 2 = 10**
6. **10 + 9 = 19**
7. **5 + 9 = 14**
8. **1 + 6 = 7**
9. **4 + 8 = 12**
10. **5 + 9 = 14**

1-10	90	80	70	60	50	40	30	20	10	0