Contare le forme

Nome:

Conta il numero di forme mostrate.

1) 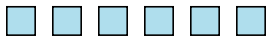

2) 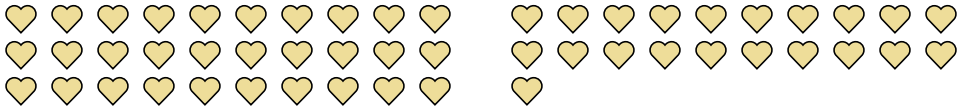

3) 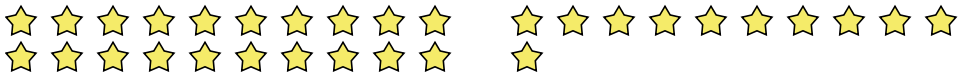

4) 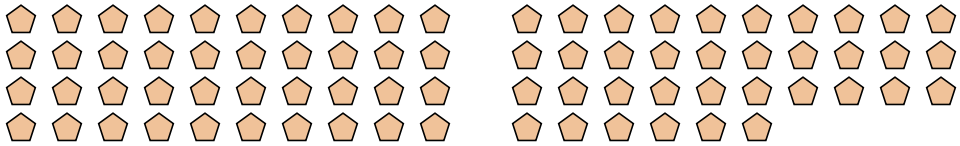

5) 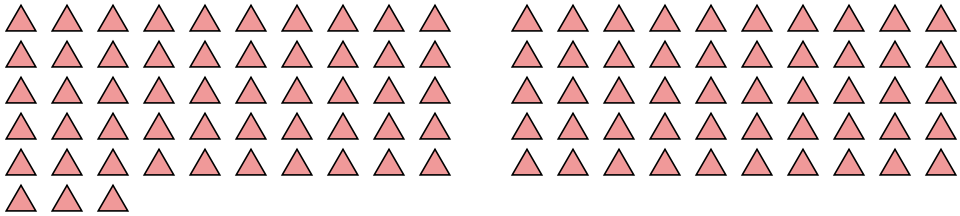

Risposte

1. _____

2. _____

3. _____

4. _____

5. _____

1-5	80	60	40	20	0

Contare le forme

Nome: **Soluzioni**

Conta il numero di forme mostrate.

1) 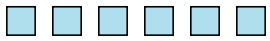

2) 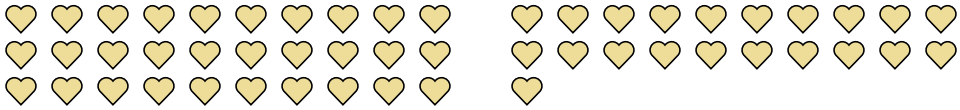

3) 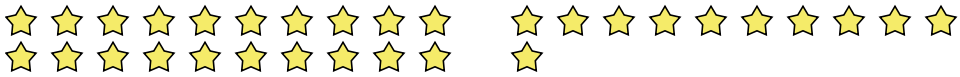

4) 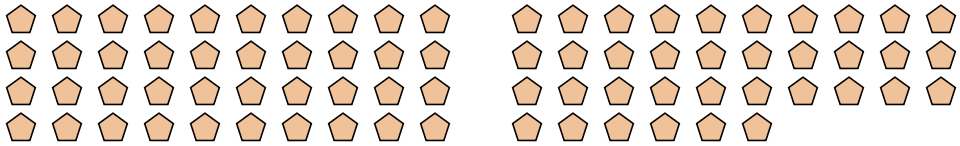

5) 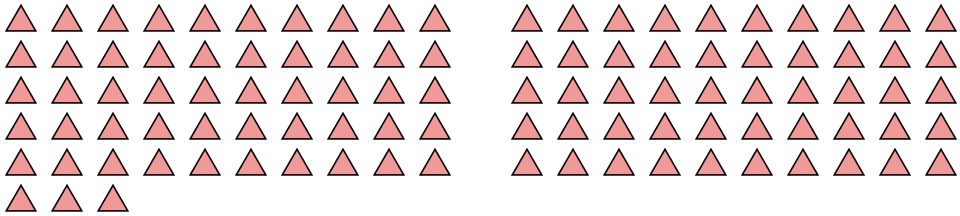

Risposte

1. **6**
2. **51**
3. **31**
4. **76**
5. **103**

1-5	80	60	40	20	0