Contare le forme

Nome:

Conta il numero di forme mostrate.

1)

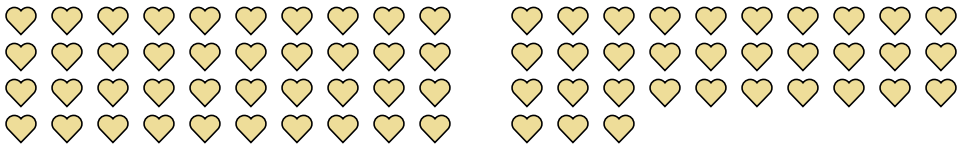

2)

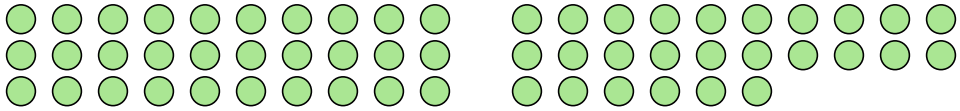

3)

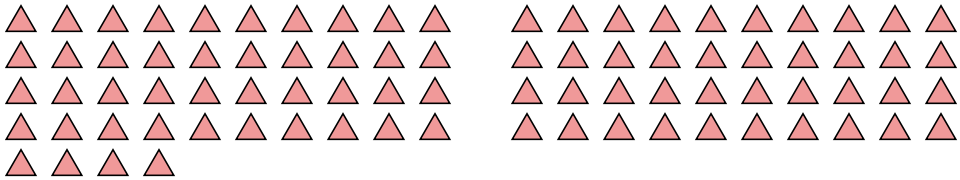

4)

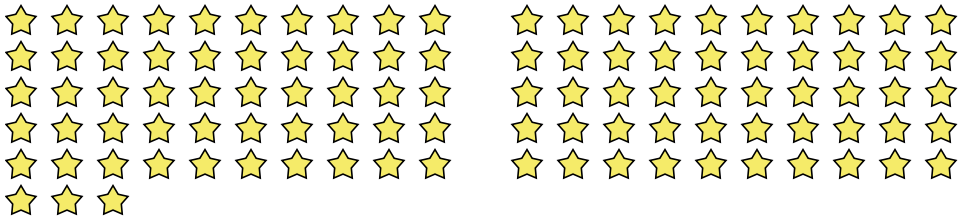

5)

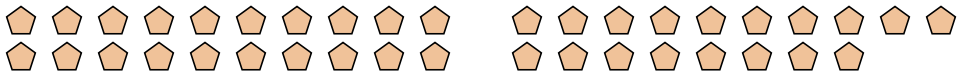

Risposte

1. _____
2. _____
3. _____
4. _____
5. _____

1-5	80	60	40	20	0

Contare le forme

Nome: **Soluzioni**

Conta il numero di forme mostrate.

1) 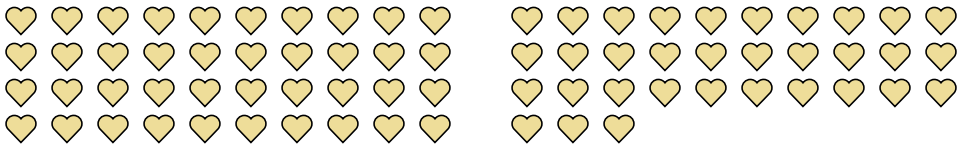

2) 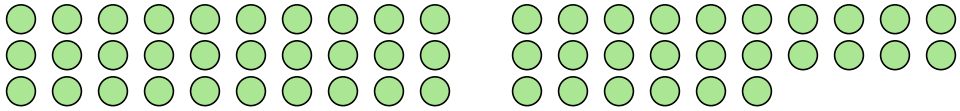

3) 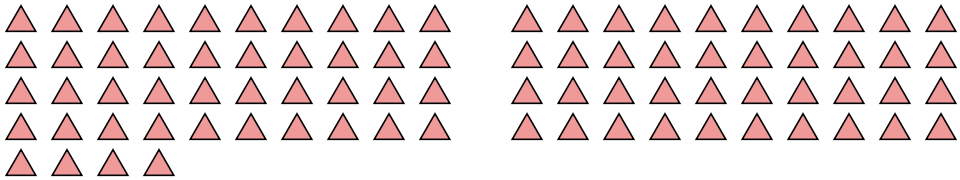

4) 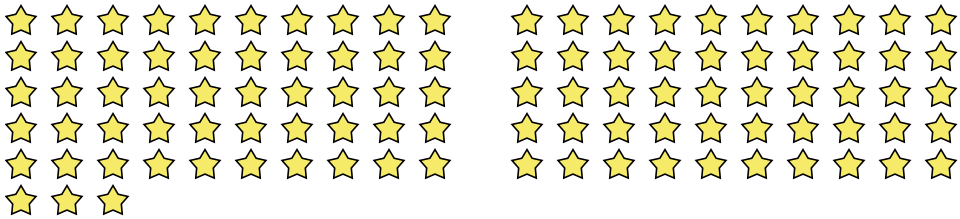

5) 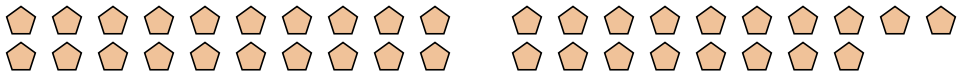

Risposte

1. **73**
2. **56**
3. **84**
4. **103**
5. **38**

1-5	80	60	40	20	0